Joint Entrance Examination (Main) - JEE(Main)

Paper Name	B. Arch (Paper 2A)
Test Date	23-06-2022
Slot	SLOT - 2
Lang	English

Q:1
Topic Name: Mathematics – Part I-Section A

ItemCode:121

Question: The equation of the plane passing through the intersection of the planes $\vec{r}\cdot\left(\hat{i}+2\hat{j}-\hat{k}\right)=3$ and $\vec{r}\cdot\left(2\hat{i}-\hat{j}+3\hat{k}\right)=2$, and parallel to the line $\frac{x-1}{1}=\frac{y-2}{2}=\frac{z-3}{1}$, is

A	$\vec{r}\cdot\left(-5\hat{i}+10\hat{j}-15\hat{k}\right)=4$
B	$\vec{r}\cdot\left(-5\hat{i}+10\hat{j}-15\hat{k}\right)=1$
C	$\vec{r}\cdot\left(-9\hat{i}+6\hat{j}-3\hat{k}\right)=4$
D	$\vec{r}\cdot\left(-9\hat{i}+6\hat{j}-3\hat{k}\right)=1$

Q:2
Topic Name: Mathematics – Part I-Section A

ItemCode:122

Question: Let $f, g : \mathbb{R} \to \mathbb{R}$ be functions defined by $f(x) = x - 7$ and $g(x) = [7 + \sin x]$, where $[t]$ is the greatest integer less than or equal to t. Then the number of points in $[0, \pi]$, where the function $fog + gof$ is not continuous, is

A	1
B	2
C	3
D	5

Q:3
Topic Name: Mathematics – Part I-Section A

ItemCode:123

Question: Let m and n be non-negative integers such that for $x \in \left(-\frac{\pi}{2}, \frac{\pi}{2}\right)$, $\tan x + \sin x = m$, $\tan x - \sin x = n$. Then the possible ordered pair (m, n) is

A	(2, 1) but not (3, 4)
B	(3, 4) but not (2, 1)
C	both (2, 1) and (3, 4)
D	neither (2, 1) nor (3, 4)

Q:4
Topic Name: Mathematics – Part I-Section A

ItemCode:124

Question: Let $f(x) = (x + 4)^2 - 4$, $x \geq -4$. Then $\{x : f(x) = f^{-1}(x)\}$ is equal to

A	$\{-4, -3, 3, 4\}$
B	$\{-3, 0, 4\}$
C	$\{-4, 3\}$
D	$\{-4, -3\}$

Q:5

Topic Name: Mathematics – Part I-Section A

ItemCode: 125

Question: Let z be a complex number and $\theta = \tan^{-1}\left(\left|\frac{\text{Im}(z)}{\text{Re}(z)}\right|\right)$ be an acute angle. If $\arg(z) = \theta - \pi$, $|\text{Re}(z)| = |\text{Re}(1-2i)^{-3}|$ and $|\text{Im}(z)| = |\text{Im}(1-2i)^{-3}|$, then $125\,\text{Im}\left(z + \frac{2i}{\bar{z}}\right)$ is equal to

A	-2752
B	-1377
C	-1152
D	-627

Q: 6

Topic Name: Mathematics – Part I-Section A

ItemCode: 126

Question: Let $A = [a_{ij}]$, $\det(A) \neq 0$, and $B = [b_{ij}]$ be two 3×3 matrices. If $b_{ij} = 3^{i-j} a_{ij}$ for all $i, j = 1, 2, 3$ then

A	$3\det(A) = \det(B)$
B	$27\det(A) = \det(B)$
C	$\det(A) = \det(B)$
D	$\det(A) = 27\det(B)$

Q: 7

Topic Name: Mathematics – Part I-Section A

ItemCode: 127

Question: Let A be a 3×3 symmetric matrix with integer entries. If the sum of all the diagonal elements of A^2 is 2, then the total number of such matrices A is equal to

A	12
B	6
C	18
D	24

Q: 8

Topic Name: Mathematics – Part I-Section A

ItemCode: 128

Question: If $(20_{C_1})^2 + 2(20_{C_2})^2 + 3(20_{C_3})^2 + \ldots + 20(20_{C_{20}})^2 = K$, then $\frac{(20!)^2 K}{40!}$ is equal to

A	$\frac{1}{10}$
B	$\frac{1}{5}$
C	5
D	10

Q: 9

Topic Name: Mathematics – Part I-Section A

ItemCode: 129

Question: Let $y = y(x)$ be the solution of the differential equation $xdy + ydx = xy^2dx$, which passes through $(1, 1)$. Then $y(e^{\pi})$ is equal to

A	$\frac{e^{-\pi}}{1+\pi}$

B	$\frac{e^{-\pi}}{1-\pi}$
C	$\frac{e^{\pi}}{1+\pi}$
D	$\frac{e^{\pi}}{1-\pi}$

Q:10
Topic Name: Mathematics – Part I-Section A

ItemCode:1210

Question: Let $f: [-2a, 2a] \to \mathbb{R}$ be a thrice differentiable function and g be defined as $g(x) = f(a+x) + f(a-x)$. If m is the minimum number of roots of $g'(x) = 0$ in the interval $(-a, a)$ and n is the minimum number of roots of $g'''(x) = 0$ in the interval $(-a, a)$, then $m + n$ is equal to

A	1
B	2
C	4
D	5

Q:11
Topic Name: Mathematics – Part I-Section A

ItemCode:1211

Question: Let $y = y(x)$ be the solution of the initial value problem $2x\frac{dy}{dx} = 3xe^{\frac{y}{x}} + 2y$, $y(1) = \log_e 3$. Then $y\left(\frac{1}{e}\right)$ is equal to

A	$-\frac{1}{e}\log_e\left(\frac{11}{6}\right)$
B	$\frac{1}{e}\log_e\left(\frac{11}{6}\right)$
C	$-\frac{2}{e}\log_e\left(\frac{11}{6}\right)$
D	$\frac{3}{e}\log_e\left(\frac{11}{6}\right)$

Q:12
Topic Name: Mathematics – Part I-Section A

ItemCode:1212

Question: Let $f(t) = \int_0^t e^{x^2}\left((1+2x^2)\sin x + x\cos x\right)dx$. Then the value of $f(\pi) - f\left(\frac{\pi}{2}\right)$ is equal to

A	$-\pi\, e^{\pi^2/4}$
B	$-\frac{\pi}{2}\, e^{\pi^2/4}$
C	$\frac{\pi}{2}\, e^{\pi^2/4}$
D	$\pi\, e^{\pi^2/4}$

Q:13
Topic Name: Mathematics – Part I-Section A

ItemCode:1213

Question: Let $f : [-2, 2] \to \mathbb{R}$ be defined by $f(x) = x\sqrt{4-x^2}$. Then which one of the following is **NOT** true?

A	f has two critical points in $(-2, 2)$
B	Minimum value of f is -2.
C	$x = -2$ is a local minima.
D	f is increasing in $\left(-\sqrt{2}, \sqrt{2}\right)$

Q:14
Topic Name: Mathematics – Part I-Section A

ItemCode:1214
Question: If the lines $x + 2y = 1$ and $x - 3y = 1$ are tangents to a circle, then its centre will lie on

A	$2x - y = 1$
B	$2x - y = 2$
C	$x^2 - y^2 - 14y - 2x + 14xy + 1 = 0$
D	$x^2 + y^2 + 14y - 2x - 14xy + 1 = 0$

Q:15
Topic Name: Mathematics – Part I-Section A

ItemCode:1215
Question: The mirror image of the line $\frac{x-3}{-1} = \frac{y+2}{1} = \frac{z-1}{1}$ with respect to the plane $3x - y + 4z = 2$ is

A	$\frac{x}{-1} = \frac{y+1}{1} = \frac{z+3}{1}$
B	$\frac{x}{1} = \frac{y+1}{1} = \frac{z+3}{1}$
C	$\frac{x+1}{-1} = \frac{y}{-1} = \frac{z+2}{1}$
D	$\frac{x+1}{-1} = \frac{y}{-1} = \frac{z+2}{-1}$

Q:16
Topic Name: Mathematics – Part I-Section A

ItemCode:1216
Question: Let $\hat{a}$ and $\hat{c}$ be collinear unit vectors such that $\left(\vec{b} - 4\hat{c}\right) = -9\hat{a}$ for a vector $\vec{b}$. Then $|\vec{b}|^2$ is equal to :

A	27
B	25
C	21
D	18

Q:17
Topic Name: Mathematics – Part I-Section A

ItemCode:1217
Question: The probability that two randomly selected distinct 2-digit natural numbers have a common factor either 2 or 3 is:

A	$\frac{88}{267}$
B	$\frac{95}{267}$
C	$\frac{1}{3}$
D	$\frac{608}{1617}$

Q:18
Topic Name: Mathematics – Part I-Section A

ItemCode:1218

Question: The value of $\int_{-1}^{2} \left|x^3 \sin \pi x\right| dx$ is equal to

A	$\frac{11}{\pi}-\frac{4}{\pi^2}-\frac{6}{\pi^3}$
B	$\frac{11}{\pi}-\frac{30}{\pi^3}$
C	$\frac{11}{\pi}+\frac{4}{\pi^2}-\frac{6}{\pi^3}$
D	$\frac{11}{\pi}+\frac{30}{\pi^3}$

Q:19
Topic Name: Mathematics – Part I-Section A

ItemCode:1219

Question: The converse of the logical statement $(p \wedge (\sim q)) \Rightarrow (p \vee q)$ is equivalent to

A	p
B	q
C	$\sim p$
D	$\sim q$

Q:20
Topic Name: Mathematics – Part I-Section A

ItemCode:1220

Question: Consider ellipse $E: \frac{x^2}{9}+\frac{y^2}{4}=1$ and hyperbola $H: \frac{x^2}{a^2}-\frac{y^2}{b^2}=1$, with eccentricities e_1 and e_2, respectively. If the hyperbola H passes through the focus of the ellipse E and $e_1 : e_2 = 1:3$, then the length of latus rectum of the hyperbola H is equal to

A	$2\sqrt{5}$
B	$4\sqrt{5}$
C	$8\sqrt{5}$
D	$10\sqrt{5}$

Q:21
Topic Name: Mathematics – Part I-Section B

ItemCode:1221

Question: Let $\sqrt{3}x+y=\frac{5\sqrt{3}}{2}$ and $\sqrt{5}x+y=\frac{7\sqrt{5}}{2}$ be two normal lines to the parabola $y^2 = 2x$ at points P and Q. If the tangent lines at P and Q intersect at the point (a, b), then the value of $b^2 - a$ is equal to _____.

Q:22
Topic Name: Mathematics – Part I-Section B

ItemCode:1222

Question: If the normal to the curve $(y - x^5)^2 = x(1 + x^2)^2$ at the point $(1, 3)$ passes through the point $(\alpha, 2)$, then $|\alpha|$ is equal to _____.

Q:23
Topic Name: Mathematics – Part I-Section B

ItemCode: 1223

Question: If the system of linear equations

$2x - 3y + 5z = \beta$

$\alpha x + y + 2z = 3$

$3x - 16y + 23z = -13$

has infinitely many solutions, then $\alpha + \beta$ is equal to _____.

Q:24

Topic Name: Mathematics – Part I-Section B

ItemCode: 1224

Question: Let $f : \mathbb{N} \to \mathbb{N}$ be a function defined by

$f(n) = an^2 + bn + c$. If $f(1) = 3$, $f(2) = 6$ and $f(n) = \dfrac{f(n-1) + f(n-2) + 8n^2 - 3}{6}$

for every $n \geq 3$, then $f(100)$ is equal to _____ .

Q:25

Topic Name: Mathematics – Part I-Section B

ItemCode: 1225

Question: If the coefficient of x^8 in the expansion of $(1 - x^2)^3 (1 + 2x^3)^7 (1 + x^4)^5$ is β, then $|\beta|$ is equal to _____.

Q:26

Topic Name: Mathematics – Part I-Section B

ItemCode: 1226

Question: If for real numbers α and β, $\int \dfrac{1 + x\cos x}{x(1 - x^2 e^{2\sin x})} dx = \alpha \log_e \left| \dfrac{1}{x^2 e^{2\sin x}} - \beta \right| + \text{constant}$,

then the value of $10(\alpha + \beta)$ is equal to _____.

Q:27

Topic Name: Mathematics – Part I-Section B

ItemCode: 1227

Question: If the mean and variance of the observations 2, 6, α, 10, 12, β, 15 are 9 and 18 respectively, then $\alpha\beta$ equals _____.

Q:28

Topic Name: Mathematics – Part I-Section B

ItemCode: 1228

Question: The number of real solutions of the equation $e^{4x} + 4e^{3x} - e^{2x} - 10e^x + 6 = 0$ is equal to _____.

Q:29

Topic Name: Mathematics – Part I-Section B

ItemCode: 1229

Question: Let A_1, A_2, A_3 ..... be an increasing G.P. of positive real numbers. If $A_6 = 49A_2$ and $A_6 + A_3A_5 = 8$, then $A_7 (A_1 + A_3)$ is equal to _____.

Q:30

Topic Name: Mathematics – Part I-Section B

ItemCode: 1230

Question: Suppose that $\vec{a}$, $\vec{b}$ and $\vec{c}$ are non-coplanar vectors in $\mathbb{R}^3$. Let the components of a vector $\vec{n}$ along $\vec{a}$, $\vec{b}$ and $\vec{c}$ be 2, 5 and 3 respectively. If the components of this vector $\vec{n}$ along $\vec{a} + 2\vec{b} - \vec{c}$, $-2\vec{a} + \vec{b} + \vec{c}$ and $\vec{a} - \vec{b} - 2\vec{c}$ are x, y and z respectively, then the value of $x + y - 4z$ is equal to _____.

Q:31

Topic Name: Aptitude Test – Part II

ItemCode:41231

Question: 'Amar Jawan Jyoti' which was conceptualised & constructed after Indo-Pakistan war of 1971, is now merged with flame of…

A	New Parliament Building
B	National War Memorial
C	Wagah Border, Punjab
D	Rastrapati Bhawan

Q:32
Topic Name: Aptitude Test – Part II

ItemCode:41232

Question: Which amongst the following author has wrote the famous book "The Death and Life of Great American Cities".

A	Charles Comea
B	Richard Meier
C	Laurie Baker
D	Jane Jacob

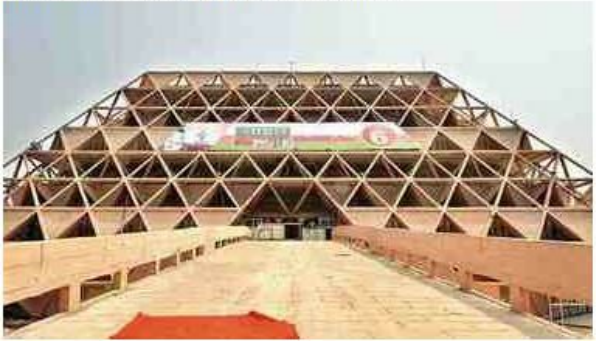

Q:33
Topic Name: Aptitude Test – Part II

ItemCode:41233

Question: "The Hall of Nations" in Pragati Maidan at New Delhi was designed essentially a three dimensional space with unit of-

A	A spheroid
B	A Decahedron
C	An Octahedron
D	A Tetrahedron

Q:34
Topic Name: Aptitude Test – Part II

ItemCode:41234

Question: Write the full form of 'CPCB'.

A	Center Polluted Control Board
B	Central Pollution Control Board
C	Central Polluted and Control Board
D	Center for Pollution and Climate Board

Q:35
Topic Name: Aptitude Test – Part II

ItemCode:41235

Question: The Basilica of Bom Jesus, a UNESCO world heritage site is located in which state of India ?

A	Daman
B	Kerala

C	Goa
D	Andaman and Nicobar Island

Q:36
Topic Name: Aptitude Test – Part II

ItemCode:41236
Question: The 'Vitruvian Man' is a drawing made by…

A	Rambrant
B	Raphael
C	Leonardo da Vinci
D	Picasso

Q:37
Topic Name: Aptitude Test – Part II

ItemCode:41237
Question: In which of the following Indian state 'The Garo-Khasi range' is located.

A	Mizoram
B	Meghalaya
C	Nagaland
D	Manipur

Q:38
Topic Name: Aptitude Test – Part II

ItemCode:41238
Question: Buildings situated in hills will required to consider which of the following phenomeanas, primarily?
(a) Tsunami (b) Hail (c) High Tide (d) Land slide (e) Dust storm (f) Snow

A	b, c, d
B	b, e, f
C	b, d, f
D	a, b, f

Q:39
Topic Name: Aptitude Test – Part II

ItemCode:41239
Question: 'Vienna Peace Congress' was held during which of the following years?

A	1813-1814
B	1814-1815
C	1815-1816
D	1812-1813

Q:40
Topic Name: Aptitude Test – Part II

ItemCode:41240
Question: Which of the following is the longest river of the peninsular India ?

A	Narmada
B	Godavari
C	Mahanadi
D	Tapi

Q:41
Topic Name: Aptitude Test – Part II

ItemCode:41241
Question: At the summer solstice, the sun rises in which direction?

A	East
B	West
C	Far to the North-East
D	Far North-West

Q:42
Topic Name: Aptitude Test – Part II

ItemCode:41242
Question: Match the Architectural style given in List-I with the famous Building in List-II

List-I	List-II
A. Industrial Building Style	I. The Burlin Brain Library, Burlin
B. Brutalist Style	II. Westminister Abbey
C. Blogitecture Style	III. Eiffel Tower
D. Gothic Architectural Style	IV. Secretariat Building, Chandigar

Choose the correct option.

A	A-II, B-III, C-IV, D-I
B	A-III, B-IV, C-II, D-I
C	A-III, B-IV, C-I, D-II
D	A-IV, B-I, C-II, D-III

Q:43
Topic Name: Aptitude Test – Part II

ItemCode:41243
Question: Given below are two statements-
Statement-I: Taj Mahal is placed on the northen extremity of the bagh instead of middle to take advantage of the river bank.
Statement II: The white Marble of Taj Mahal is used to achieve contrast with the red sandstone of the surrounding structures.

A	Both Statement I and Statement II are correct
B	Both Statement I and Statement II are not correct
C	Statement I is correct but Statement II is not correct
D	Statement I is not correct but Statement II is correct

Q:44
Topic Name: Aptitude Test – Part II

ItemCode:41244
Question: How many minimum points are required to connect to create a 2D plane?

A	One
B	Three
C	Two
D	Four

Q:45
Topic Name: Aptitude Test – Part II

ItemCode:41245
Question: An external wall of a room has 4 opening for windows (i.e. A, B, C, D). size of A and B are same i.e. having width of 1.0 m and height 1.5 m. Height of C and D is same as of A and B. Width of C is 2.5 m, what is the width of D, if total opening area is 9 m^2.

A	1.0 m
B	1.5 m

C	2.5 m
D	2.0 m

Q:46
Topic Name: Aptitude Test – Part II

ItemCode:41246
Question: Prestigious international Aga Khan award winning project, 'Slum Networking', a community driven approach, at Indore is designed by ___?

A	Himanshu Parikh
B	Uttam Jain
C	Hasmukh Patel
D	Neelam Manjunath

Q:47
Topic Name: Aptitude Test – Part II

ItemCode:41247
Question: 'The Garden of the Heart' documentary is based on which of the following renowned architect ?

A	Santiago Culatrava
B	Renzo Piano
C	Kisho Kurokawa
D	Joseph Allen Stein

Q:48
Topic Name: Aptitude Test – Part II

ItemCode:41248
Question:

List-I	List-II
A. 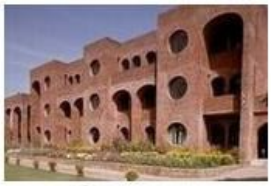	I. India Habitat Centre by Stein Joseph
B. 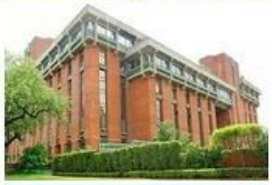	II. Guggenheim Museum by Frank Lloyd wright
C. 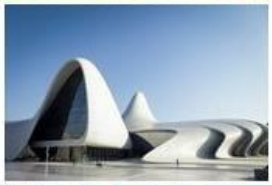	III. Modern school, New Delhi by Jasbir Sachdev & Rosmerry Sachdev
D. 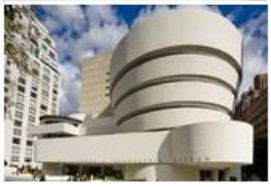	IV. Heydear Aliyev Centre by Zaha Hadid

A	A-I, B-II, C-III, D-IV
B	A-III, B-I, C-II, D-IV
C	A-III, B-I, C-IV, D-II
D	A-I, B-III, C-IV, D-II

Q:49
Topic Name: Aptitude Test – Part II

ItemCode:41249

Question: Identify the missing number in given image.

36	100	16
49	100	9
64	?	25

A	100
B	169
C	122
D	121

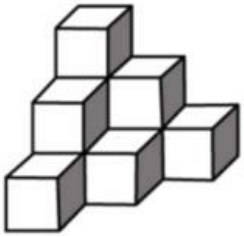

Q:50
Topic Name: Aptitude Test – Part II

ItemCode:41250

Question: Identify the number of cubes in given question image.

A	12
B	10
C	11
D	07

Q:51
Topic Name: Aptitude Test – Part II

ItemCode:41251

Question: Answer figure shows four parts of an image. After joining these four parts which answer figure will show the exact copy of the question figure ?

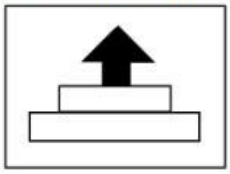

A

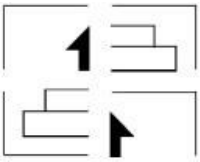

B

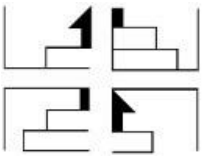

C

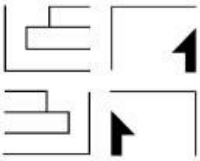

D 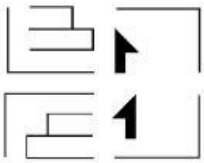

Q:52
Topic Name: Aptitude Test – Part II

ItemCode:41252

Understand the relationship between 1 and 2. Choose the missing figure from the given options, such that a similar relationship is established between 3 and 4.

Question: 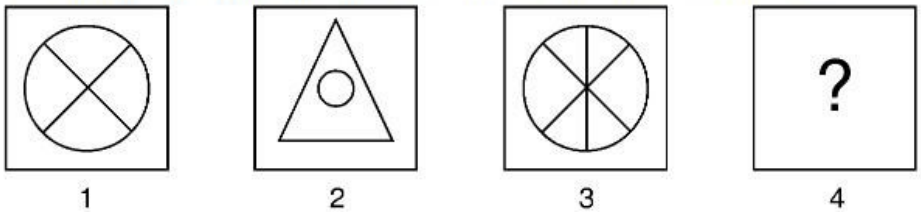

A 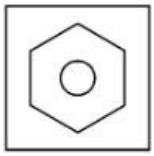

B 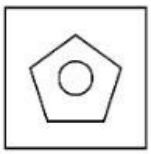

C 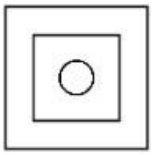

D 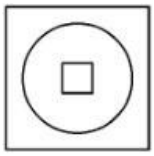

Q:53
Topic Name: Aptitude Test – Part II

ItemCode:41253

Find out the number of surfaces of given 3D object in question figure.

Question: 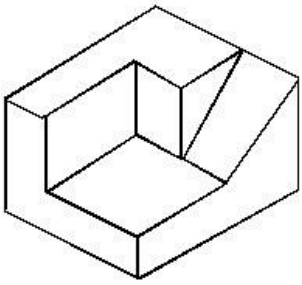

A 11

B 9

C 12

D 10

Q:54
Topic Name: Aptitude Test – Part II

ItemCode:41254

Identify the total number of triangles in question figure given below ?

Question: 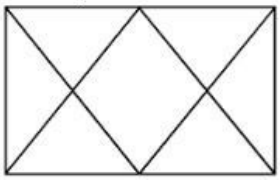

A	12
B	14
C	16
D	06

Q:55

Topic Name: Aptitude Test – Part II

ItemCode:41255

Question: Which of the following compositions best suits for 'Variety'?

A 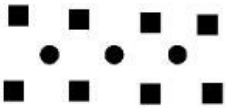

B 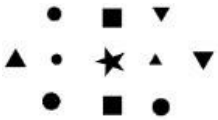

C 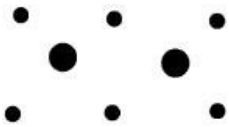

D 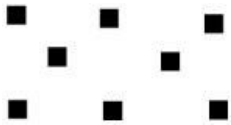

Q:56

Topic Name: Aptitude Test – Part II

ItemCode:41256

Identify the total number of rectangles in given image.

Question: 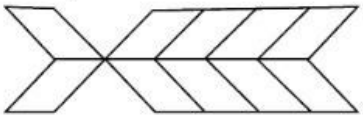

A	20
B	22
C	10
D	16

Q:57

Topic Name: Aptitude Test – Part II

ItemCode:41257

Which of the answer figure will complete the sequence of the three problem figures?

Question: 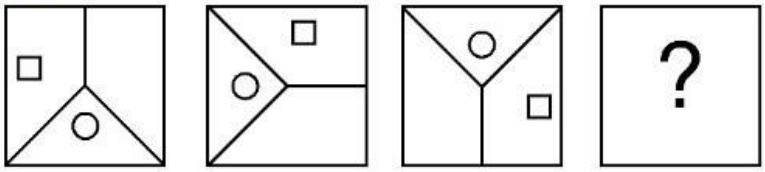

A

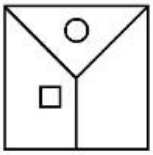

B

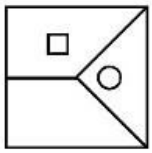

C

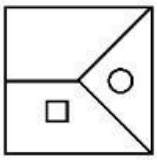

D

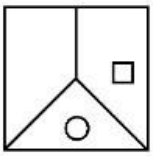

Q:58
Topic Name: Aptitude Test – Part II

ItemCode:41258

Question: Shown below are mirror images of wall clock. Which one of the options shows time 21.16 correctly ?

A

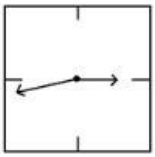

B

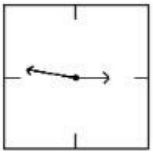

C

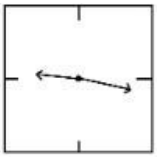

D

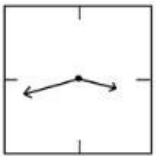

Q:59
Topic Name: Aptitude Test – Part II

ItemCode:41259

Question: Which one of the answer figure is the most appropriate mirror image of the problem figure with respect to 'X-X'?

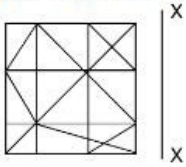

A

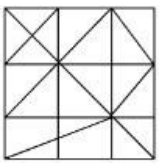

B

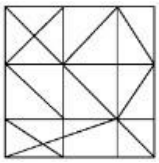

C

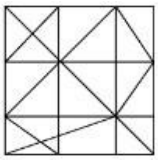

D

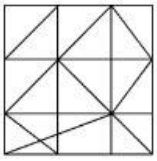

Q:60
Topic Name: Aptitude Test – Part II

ItemCode:41260

Question figure shows top view/plan, Front elevation and Right side elevation of the same object. Identify the most appropriate 3D view of this object from given answer figures.

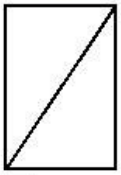

Top

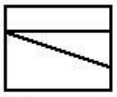

Front elevation

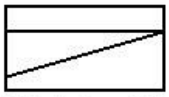

Right side elevation

Question:

A

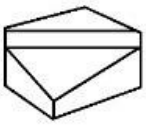

B

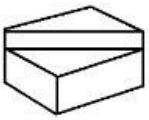

C

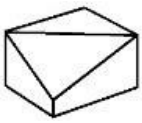

D

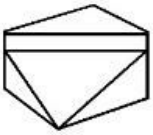

Q:61
Topic Name: Aptitude Test – Part II

ItemCode:41261

Question figure shows top view/plan of an object. Looking in the direction of arrow, identify the most appropriate elevation from given answer figures.

Question:

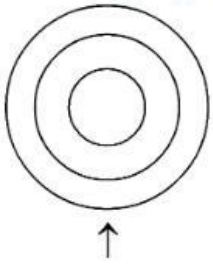

A

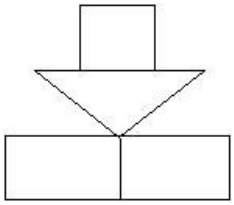

B

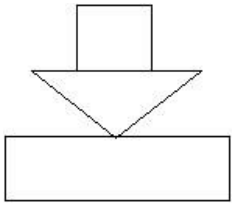

C

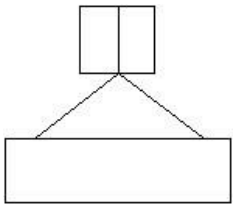

D

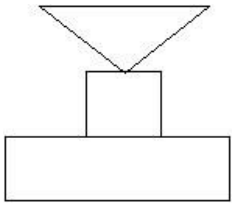

Q:62

Topic Name: Aptitude Test – Part II

ItemCode:41262

Question figure shows plan of an object. Looking in the direction of arrow identify the correct elevation from given answer figures.

Question:

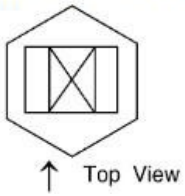

A

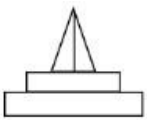

B

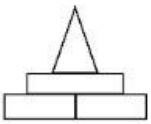

C

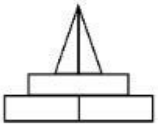

D

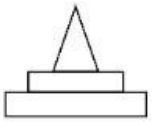

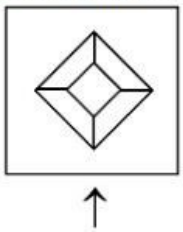

Q:63
Topic Name: Aptitude Test – Part II

ItemCode:41263

Question figure shows plan of an object. Looking in the direction of arrow, identify the correct elevation from given answer figures.

Question:

A

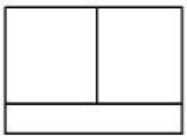

B

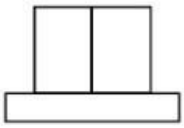

C

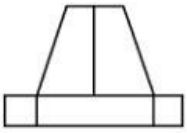

D

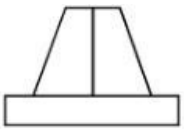

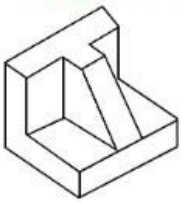

Q:64
Topic Name: Aptitude Test – Part II

ItemCode:41264

Question figure shows 3D view of an object. Identify the most appropriate top view/plan of given 3D object from answer figures.

Question:

A

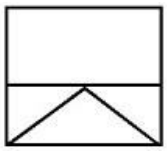

B

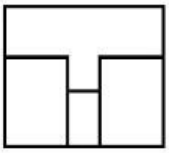

C

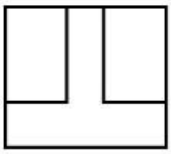

D

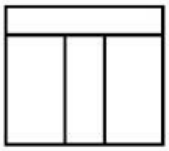

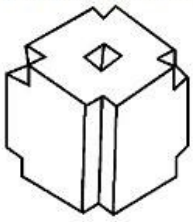

Q:65
Topic Name: Aptitude Test – Part II

ItemCode:41265

Question figure shows 3D view of an object. Identify the correct top view/plan of given 3D object from answer figures.

Question:

A

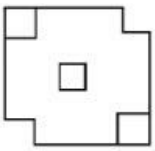

B

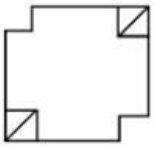

C

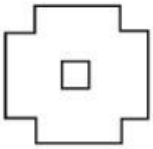

D

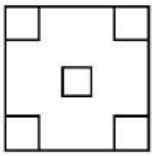

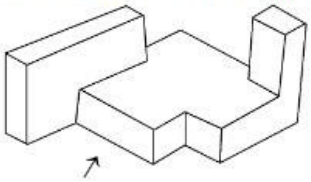

Q:66
Topic Name: Aptitude Test – Part II

ItemCode:41266

Question figure shows 3D view of an object. Looking in the direction of arrow identify the most appropriate elevation from given answer figures.

Question:

A

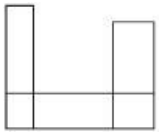

B

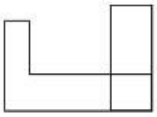

C

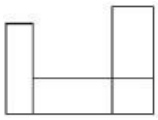

D

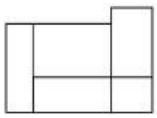

Q:67
Topic Name: Aptitude Test – Part II

ItemCode:41267

Question figure shows 3D view of an object. Looking in the direction of arrow, identify the most appropriate elevation from given answer figures.

Question:

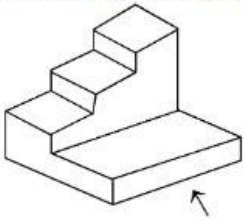

A

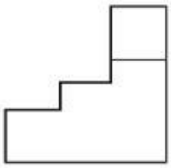

B

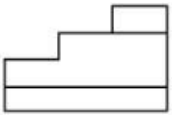

C

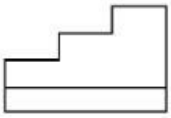

D

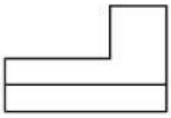

Q:68

Topic Name: Aptitude Test – Part II

ItemCode:41268

Question figure shows 3D view of an object. Looking in the direction of arrow, identify the most appropriate elevation from given answer figures.

Question:

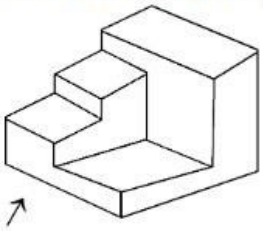

A

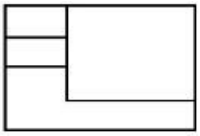

B

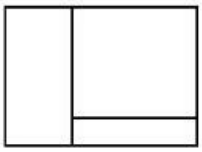

C

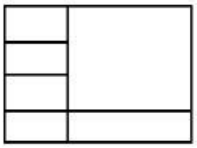

D

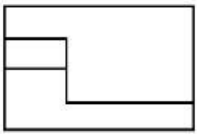

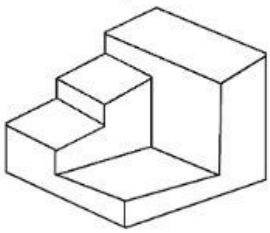

Q:69

Topic Name: Aptitude Test – Part II

ItemCode:41269

Question figure shows 3D view of an object. Identify the most appropriate top view/plan of the object, from given answer figures.

↓

Question:

A

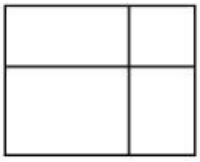

B

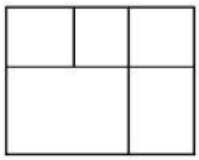

C

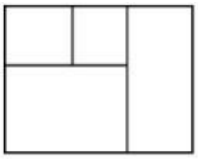

D

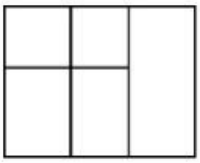

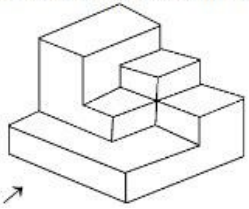

Q:70

Topic Name: Aptitude Test – Part II

ItemCode:41270

Question figure shows 3D view of an object. Looking in the direction of arrow, identify the most appropriate elevation from given answer figures.

Question: ↗

A

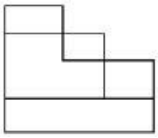

B

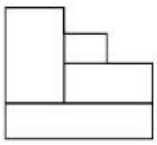

C

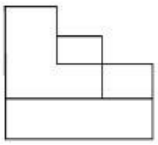

D

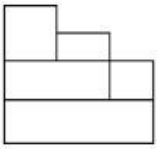

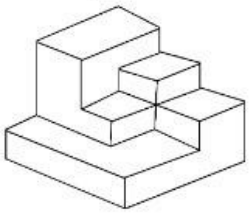

Q:71
Topic Name: Aptitude Test – Part II

ItemCode:41271

Question figure shows 3D view of an object. Identify the correct top view/plan of an object from given answer figures.

↓

Question:

A

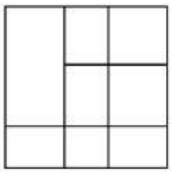

B

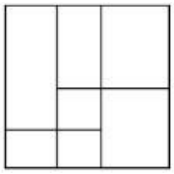

C

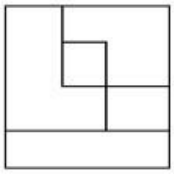

D

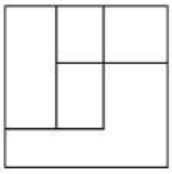

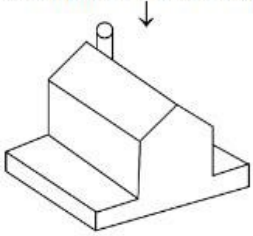

Q:72
Topic Name: Aptitude Test – Part II

ItemCode:41272

Question figure shows 3D view of an object. Identify the most appropriate top view/plan of given object from answer figures.

↓

Question:

A

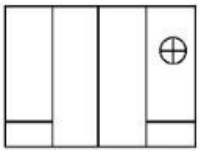

B

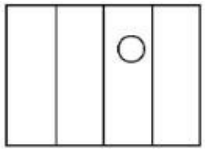

C

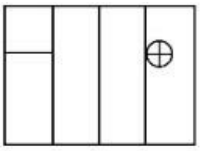

D

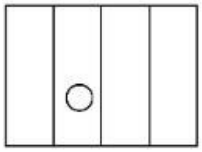

Q:73
Topic Name: Aptitude Test – Part II

ItemCode:41273

Question figure shows 3D view of an object. Looking in the direction of arrow, identify the most appropriate elevation from given answer figures.

Question:

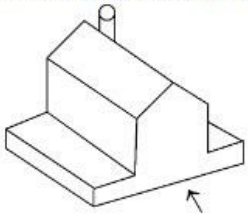

A

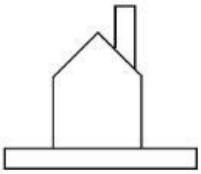

B

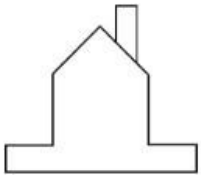

C

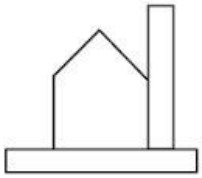

D

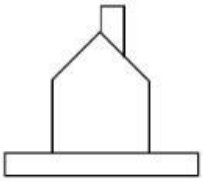

Q:74
Topic Name: Aptitude Test – Part II

ItemCode:41274

Question figure shows 3D view of an object. Looking in the direction of arrow identify the most appropriate elevation from given answer figures.

Question:

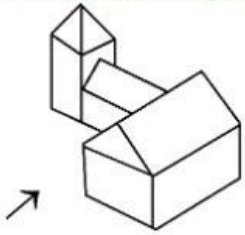

A

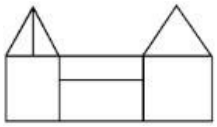

B

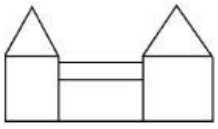

C

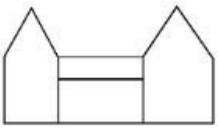

D

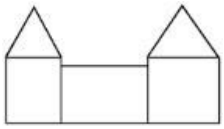

Q:75
Topic Name: Aptitude Test – Part II

ItemCode:41275

Question figure shows 3D view of an object. Identify the correct top view, plan of given object from answer figures.

Question:

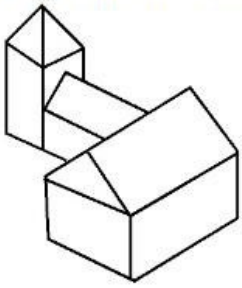

A

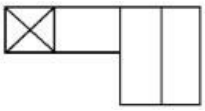

B

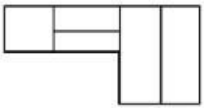

C

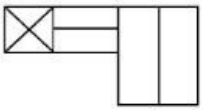

D

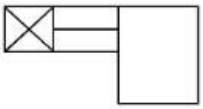

Q:76
Topic Name: Aptitude Test – Part II

ItemCode:41276

In the question figure A and B have certain relation. Choose one of the answer figures from given options, so that similar relation will be established between C and D.

Question:

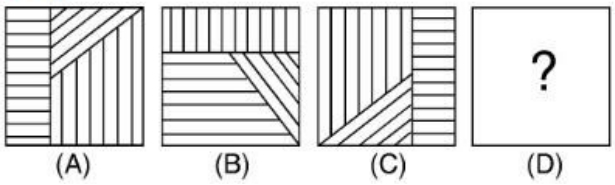

A

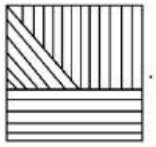

B

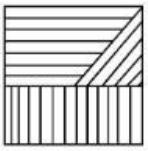

C

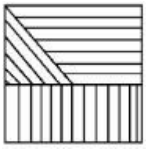

D

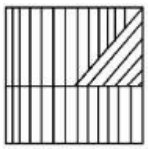

Q:77
Topic Name: Aptitude Test – Part II

ItemCode:41277

Which of the following answer figures will perfectly interlock with the bottom of the question figure.

Question:

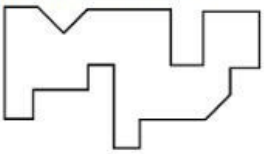

A

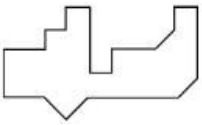

B

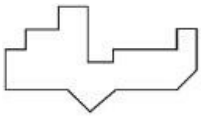

C

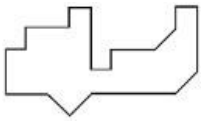

D

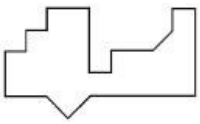

Q:78
Topic Name: Aptitude Test – Part II

ItemCode:41278

Find out which of the answer figures completes the matrix sequence of question figure.

Question:

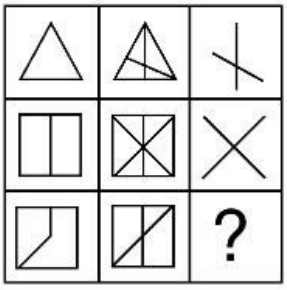

A

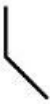

B

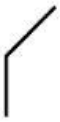

C

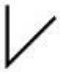

D

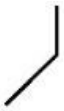

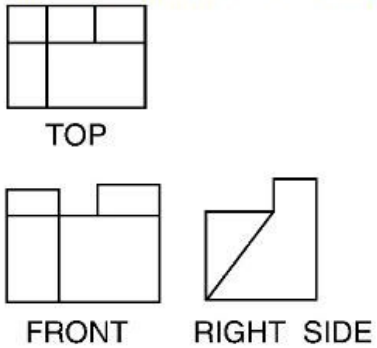

Q:79
Topic Name: Aptitude Test – Part II

ItemCode:41279

Question figure shows top view/plan, front elevation and right hand side elevation of an object. Identify the most appropriate 3D view of this object.

Question:

A

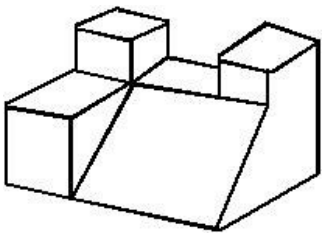

B

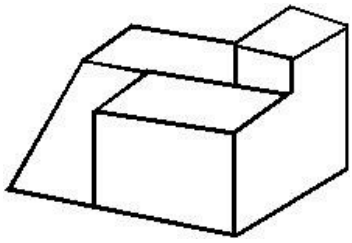

C

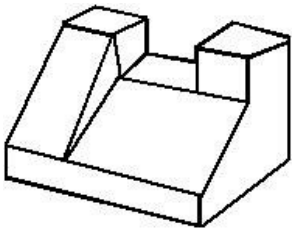

D

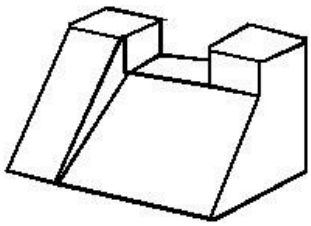

Q:80
Topic Name: Aptitude Test – Part II

ItemCode:41280

Question figure shows top view/plan, front elevation and right hand side elevation of an object. Identify the most appropriate 3d view of this object.

Question:

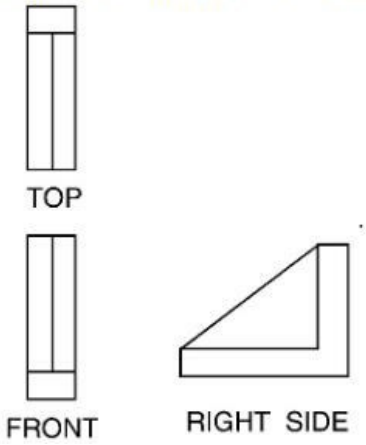

A

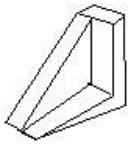

B

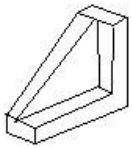

C

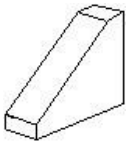

D

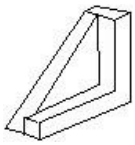

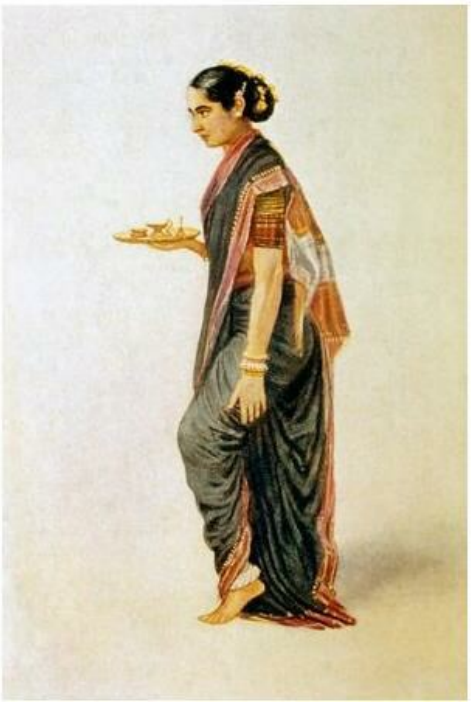

Q:81
Topic Name: Drawing Test – Part III

ItemCode:41281

Draw a proportionate sketch of given reference image. Use any black & white rendering technique for shading.

Question:

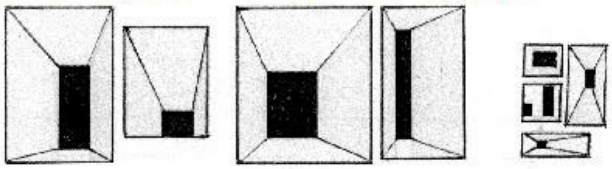

Q:82
Topic Name: Drawing Test – Part III

ItemCode:41282

Question:

Draw a picture of any sports event you have attended. Use colours of your choice to render the picture.

OR

Using given figure of various sizes create a Jali partition of suitable size. Use colours of your choice to render the composition.